2007 U. S. NATIONAL CHEMISTRY OLYMPIAD

NATIONAL EXAM—PART II

Prepared by the American Chemical Society Olympiad Examinations Task Force

OLYMPIAD EXAMINATIONS TASK FORCE

Arden P. Zipp, State University of New York, Cortland
Chair

Sherry Berman-Robinson, Consolidated High School, IL

Peter E. Demmin (retired), Amherst Central High School, NY

Marian Dewane, Centennial High School, ID

Kimberly Gardner, United States Air Force Academy, CO,

Preston Hayes, Glenbrook South High School, IL

David W. Hostage, Taft School, CT

Adele Mouakad, St. John's School, PR

Jane Nagurney, Scranton Preparatory School, PA

Ronald O. Ragsdale, University of Utah, UT

Todd Trout, Lancaster Country Day School, PA

DIRECTIONS TO THE EXAMINER–PART II

Part II of this test requires that student answers be written in a response booklet of blank pages. Only this "Blue Book" is graded for a score on **Part II**. Testing materials, scratch paper, and the "Blue Book" should be made available to the student only during the examination period. All testing materials including scratch paper should be turned in and kept secure until May 1, 2007, after which tests can be returned to students and their teachers for further study.

Allow time for the student to read the directions, ask questions, and fill in the requested information on the "Blue Book". When the student has completed **Part II**, or after **one hour and forty-five minutes** has elapsed, the student must turn in the "Blue Book", **Part II** of the testing materials, and all scratch paper. Be sure that the student has supplied all of the information requested on the front of the "Blue Book," and that the same identification number used for **Part I** has been used again for **Part II**.

There are three parts to the National Olympiad Examination. You have the option of administering the three parts in any order, and you are free to schedule rest-breaks between parts.

Part I	**60 questions**	**single-answer multiple-choice**	**1 hour, 30 minutes**
Part II	**8 questions**	**problem-solving, explanations**	**1 hour, 45 minutes**
Part III	**2 lab problems**	**laboratory practical**	**1 hour, 30 minutes**

A periodic table and other useful information are provided on the back page for student reference. Students should be permitted to use non-programmable calculators.

DIRECTIONS TO THE EXAMINEE–PART II

DO NOT TURN THE PAGE UNTIL DIRECTED TO DO SO. Part II requires complete responses to questions involving problem-solving and explanations. **One hour and forty-five minutes** are allowed to complete this part. Be sure to **print** your name, the name of your school, and your identification number in the spaces provided on the "Blue Book" cover. (Be sure to use the **same** identification number that was coded onto your Scantron® sheet for **Part I**.) Answer all of the questions in order, and use both sides of the paper. Do not remove the staple. Use separate sheets for scratch paper and do **not** attach your scratch paper to this examination. When you complete **Part II** (or at the end of one hour and forty-five minutes), you must turn in all testing materials, scratch paper, and your "Blue Book." Do not forget to turn in your U.S. citizenship statement before leaving the testing site today.

1.

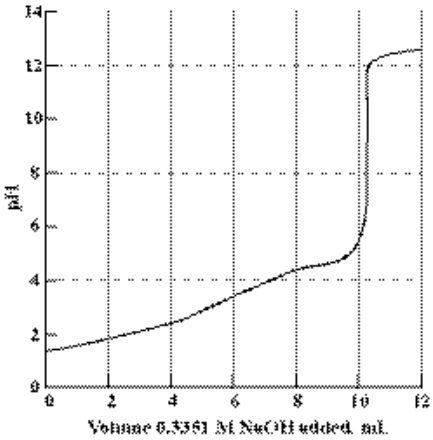

(12%) Compound X contains 2.239% hydrogen, 26.681% carbon and 71.080 % oxygen by mass. The titration of 0.154 g of this compound with 0.3351 M KOH produces the curve shown.

a. Determine the empirical formula of the compound.
b. Calculate its molar mass and give its molecular formula.
c. When $K_2Cr_2O_7$ is reacted with X in acidic solution the products are chromium(III) ions and carbon dioxide. Describe the color change that accompanies this reaction.
d. Write a balanced ionic equation for this reaction.
e. Find the volume of dry carbon dioxide that could be collected at 22 °C and 738 mm Hg when 0.839 g of compound X is reacted with an excess of $K_2Cr_2O_7$.

a) convert masses to moles:

$$2.239 \text{ g H} \times \left(\frac{1 \text{ mol}}{1.008 \text{ g}}\right) = 2.221 \text{ mol } (\div 2.157) = 1.03$$

$$26.681 \text{ g C} \times \left(\frac{1 \text{ mol}}{12.011 \text{ g}}\right) = 2.157 \text{ mol } (\div 2.157) = 1$$

$$71.08 \text{ g O} \times \left(\frac{1 \text{ mol}}{16.00 \text{ g}}\right) = 4.443 \text{ mol } (\div 2.15) = 2.06$$

These numbers are close enough to whole numbers that the empirical formula must be CHO_2

b) Obtain molar mass from titration (estimate endpoint at 10.4 mL)

Mol NaOH = 0.3351 mol/L × 0.0104 L = 0.00348 mol
molar mass = 0.154 g ÷ 0.00348 mol = 44.2 g/mol (× 2 because titration curve is diprotic) = 88.4 g/mol
The molar mass is 88.4 g/mol, the empirical formula molar mass is 45.02. This value is close to half the value of the experimentally determined molar mass, so the molecular formula must be $C_2H_2O_4$.

c) The color change will be from orange for $Cr_2O_7^{2-}$ to green for Cr^{3+}.

d) The balanced ionic equation is: $Cr_2O_7^{2-} + 3H_2C_2O_4 + 8H^+ \rightarrow 2Cr^{3+} + 6CO_2 + 7H_2O$

e) Do the stoichiometry for oxalic acid to carbon dioxide, then calculate volume using ideal gas law.

$$0.839 \text{ g } H_2C_2O_4 \times \left(\frac{1 \text{ mol } H_2C_2O_4}{90.04 \text{ g } H_2C_2O_4}\right) \times \left(\frac{6 \text{ mol } H_2C_2O_4}{3 \text{ mol } H_2C_2O_4}\right) = 0.0186 \text{ mol } H_2C_2O_4$$

$$V = \frac{nRT}{P} = \frac{(0.0186 \text{ mol})(0.0821 \text{ L} \cdot \text{atm} \cdot \text{mol}^{-1} \cdot \text{K}^{-1})(295 \text{ K})}{\left(738 \text{ mmHg} \times \left(\frac{1 \text{ atm}}{760 \text{ mmHg}}\right)\right)} = 0.464 \text{ L}$$

2. (15%) Coffee cup calorimetry experiments can be used to obtain ΔH_f° for magnesium oxide.

a. Write a balanced equation for the formation of magnesium oxide, whose enthalpy change is ΔH_f°.
b. To determine the heat capacity of the calorimeter, 49.6 mL of 1.01 M HCl are reacted with 50.1 mL of 0.998 M NaOH. The solution's temperature increases by 6.40°C. Determine the heat capacity of the calorimeter. You may assume the solution's specific heat capacity is 4.025 $J \cdot g^{-1} \cdot °C^{-1}$ and the enthalpy of neutralization is –55.9 kJ per mole of H_2O.
c. When 0.221 g of magnesium turnings are added to 49.9 mL of 1.01 M HCl and 49.7 mL of H_2O in the same calorimeter, the temperature increases by 9.67°C. Write a balanced equation for the reaction that occurs and calculate the ΔH per mole of

magnesium. (Assume the solution's specific heat capacity is 3.862 $J \cdot g^{-1} \cdot {}^\circ C^{-1}$ and the calorimeter constant is the value obtained in b.)

d. When 0.576 g of MgO react with 51.0 mL of 1.01 M HCl and 50.1 mL of H_2O in the same calorimeter the temperature rises 4.72˚C. Write a balanced equation for this reaction and calculate its ΔH per mole of MgO using the same assumptions as in part c.

e. Use the above results and ΔH_f° of $H_2O(l)$ (–285.8 $kJ \cdot mol^{-1}$) to calculate ΔH_f° of magnesium oxide.

a) $Mg(s) + \frac{1}{2}O_2(g) \rightarrow MgO(s)$

b) First, determine the limiting reactant:

Mol HCl = 1.01 mol/L × 0.0496 L = 0.00501 mol HCl

Mol NaOH = 0.998 mol/L × 0.0501 L = 0.0500 mol NaOH , so because it is a 1:1 stoichiometry, NaOH is limiting.

Via the enthalpy from the neutralization reaction, $HCl(aq) + NaOH(aq) \rightarrow NaCl(aq) + H_2O(l)$ $\Delta H = -55.9$ kJ/mol we can calculate,

$$0.0500 \text{ mol NaOH} \times \left(\frac{-55.9 \text{ kJ}}{1 \text{ mol NaOH}}\right) = -2.795 \text{ kJ}$$

Account for heat taken up by the solution, so the rest is taken up by the calorimeter:

Total volume of solution is 49.6 mL + 50.1 mL = 99.7 mL (no information is provided about density, so the simplest assumption is to use 1.00 g) so we have 99.7 g solution. Using the given specific heat capacity the heat absorbed by the solution is,

$$\text{heat} = 99.7 \text{ g} \times 4.025 \text{ J} \cdot \text{g}^{-1} \cdot {}^\circ\text{C}^{-1} \times 6.40 \text{ }^\circ\text{C} = 2568 \text{ J (heat absorbed by the solution)}$$

Now we can calculate the heat absorbed by the calorimeter: 2795 J – 2568 J = 227 J absorbed by the calorimeter.

So the heat capacity of the calorimeter is 227 J / 6.40 ºC = 35.5 $J \cdot {}^\circ C^{-1}$

c) The reaction of magnesium with an acid is: $Mg + 2H^+ \rightarrow Mg^{2+} + H_2$

Total mass is: 99.6 g solution + 0.221 g Mg = 99.821 g

Total heat is heat absorbed by solution + heat absorbed by calorimeter:

$$\text{heat solution} = 99.821 \text{ g} \times 3.862 \text{ J} \cdot \text{g}^{-1} \cdot {}^\circ\text{C}^{-1} \times 9.67 \text{ }^\circ\text{C} = 3728 \text{ J}$$

$$\text{heat calorimeter} = 35.5 \text{ J} \cdot {}^\circ\text{C}^{-1} \times 9.67 \text{ }^\circ\text{C} = 343 \text{ J}$$

Total heat = 3728 J + 343 J = 4071 J

This is heat given off by 0.221 g Mg (using molar mass): $0.221 \text{ g Mg} \times \left(\frac{1 \text{ mol}}{24.31 \text{ g}}\right) = 0.00909 \text{ mol Mg}$

Thus, $\frac{-4071 \text{ J}}{0.00909 \text{ mol}} = -4.479 \times 10^5 \text{ J} \cdot \text{mol}^{-1} = -447.9 \text{ kJ} \cdot \text{mol}^{-1}$

d) The reaction is: $MgO + 2H^+ \rightarrow Mg^{2+} + H_2O$

First determine moles reacted: $0.576 \text{ g MgO} \times \left(\frac{1 \text{ mol}}{40.31 \text{ g}}\right) = 0.0143 \text{ mol MgO}$

Once again, total heat is heat absorbed by solution + heat absorbed by calorimeter: (and solution mass includes MgO)

$$\text{heat solution} = 101.676 \text{ g} \times 3.862 \text{ J} \cdot \text{g}^{-1} \cdot {}^\circ\text{C}^{-1} \times 4.72 \text{ }^\circ\text{C} = 1853 \text{ J}$$

$$\text{heat calorimeter} = 35.5 \text{ J} \cdot {}^\circ\text{C}^{-1} \times 4.72 \text{ }^\circ\text{C} = 168 \text{ J}$$

Total heat = 1853 J + 168 J = 2021 J

Thus, $\frac{-2021 \text{ J}}{0.0143 \text{ mol}} = -1.413 \times 10^5 \text{ J} \cdot \text{mol}^{-1} = -141.3 \text{ kJ} \cdot \text{mol}^{-1}$

e) Now construct a series of reactions that when summed are the formation reaction for MgO:

$Mg^{2+} + H_2O \rightarrow MgO + 2H^+$ $\Delta H = 141.3 \text{ kJ} \cdot \text{mol}^{-1}$

$Mg + 2H^+ \rightarrow Mg^{2+} + H_2$ $\Delta H = -447.9 \text{ kJ} \cdot \text{mol}^{-1}$

Summed: These reaction yield:

$Mg + H_2O \rightarrow MgO + H_2$ $\Delta H = -306.6 \text{ kJ} \cdot \text{mol}^{-1}$

Now combine this reaction with the heat of formation for water to yield the desired result:

$$Mg + H_2O \rightarrow MgO + H_2 \qquad \Delta H = -306.6\ kJ \cdot mol^{-1}$$
$$H_2 + \tfrac{1}{2}O_2 \rightarrow H_2O \qquad \Delta H = -285.8\ kJ \cdot mol^{-1}$$
$$Mg + \tfrac{1}{2}O_2 \rightarrow MgO \qquad \Delta H = -592.4\ kJ \cdot mol^{-1}$$

3. (13%) Hydrogen sulfide, H_2S, is a weak acid that can be used to precipitate metal ions from solution selectively by controlling the pH.

Acid Ionization Constants, H_2S	
K_1	5.7×10^{-8}
K_2	1.3×10^{-13}
K_{sp}	
Bi_2S_3	1.6×10^{-72}
MnS	3.0×10^{-11}

a. Write equations to represent each of the ionization steps of H_2S.

b. Write an equation to represent the overall ionization of H_2S to form S^{2-} and $2H^+$ and calculate the equilibrium constant for this process.

c. For a solution with $[H_2S] = 0.10$ M, with $[Bi^{3+}] = [Mn^{2+}] = 1.5$ mM and $[H^+] = 10$ mM, give the formula for the metal sulfide which precipitates first and calculate the percentage of it that will remain in solution at equilibrium.

d. The pH of the solution is raised until the other metal sulfide begins to precipitate. Determine the pH of the solution at which the second metal sulfide begins to precipitate.

a)

$$H_2S \leftrightarrow H^+ + HS^- \qquad K_1 = 5.7\times10^{-8}$$
$$HS^- \leftrightarrow H^+ + S^{2-} \qquad K_2 = 1.3\times10^{-13}$$

b)

$$H_2S \leftrightarrow 2H^+ + S^{2-} \qquad K = 7.4\times10^{-21}$$

c) Calculate sulfide ion concentration:

$$K = \frac{[H^+]^2[S^{2-}]}{[H_2S]} = \frac{(0.010)^2[S^{2-}]}{(0.1)} = 7.4\times10^{-21} \text{ so } [S^{2-}] = 7.4\times10^{-18}$$

Now calculate Q and compare to K for each cation (with sulfide):

Bismuth: $K_{sp} = [Bi^{3+}]^2[S^{2-}]^3 = 1.6\times10^{-72}$

$Q = (1.5\times10^{-3})^2(7.4\times10^{-18})^3 = 9.1\times10^{-58}$

$Q > K_{sp}$ so there will be a precipitate formed.

Manganese: $K_{sp} = [Mn^{2+}][S^{2-}] = 3.0\times10^{-11}$

$Q = (1.5\times10^{-3})(7.4\times10^{-18}) = 1.1\times10^{-20}$

$Q < K_{sp}$ so there will not be a precipitate formed.

Thus – the bismuth is the first metal sulfide to precipitate. Now to calculate what percentage will remain in solution:

$$[Bi^{3+}]^2 = \frac{K_{sp}}{[S^{2-}]^3} = \frac{(1.6\times10^{-72})}{(7.4\times10^{-18})^3} = 3.95\times10^{-21} \text{ so } [Bi^{3+}] = 6.3\times10^{-11}$$

The percentage can be calculated using the ratio of the amount remaining in solution divided by the original amount:

$$\% = \frac{(6.9\times10^{-11})}{(1.5\times10^{-3})}\times100 = 4.2\times10^{-6}\%$$

d) first determine the concentration of sulfide that will result in precipitation:

$$\left[S^{2-}\right] = \frac{K_{sp}}{\left[Mn^{2+}\right]} = \frac{\left(3.0\times10^{-11}\right)}{\left(1.5\times10^{-3}\right)} = 2.0\times10^{-8}$$ Now plug this value into the equation for K from Part (c):

$$\left[H^{+}\right]^2 = \frac{K\left[H_2S\right]}{\left[S^{2-}\right]} = \frac{\left(7.4\times10^{-21}\right)\left(0.10\right)}{\left(2.0\times10^{-8}\right)} = 3.7\times10^{-14}$$ and [H+] = 1.92×10^{-7} so pH = 6.7

4. (10%) A galvanic cell is based on the half-reactions;

$Cr^{3+} + 3e^- \rightarrow Cr$ $\quad E^\circ = -0.744$ V

$Ni^{2+} + 2e^- \rightarrow Ni$ $\quad E^\circ = -0.236$ V

- **a.** Write the balanced equation for the overall cell reaction.
- **b.** State which electrode increases in mass as the cell operates. Explain your answer.
- **c.** Calculate E°_{cell}
- **d.** Determine the value of ΔG° for the cell reaction at 25°C.
- **e.** Calculate the value of K for the cell reaction at 25°C.
- **f.** Find the voltage of the cell at 25°C if $[Cr^{3+}]$ and $[Ni^{2+}]$ are both changed to 0.010 M.

a) $2Cr + 3Ni^{2+} \rightarrow 2Cr^{3+} + 3Ni$

b) The nickel electrode increases in mass as the cell operates because Ni^{2+} ions in solution are reduced there (it is the cathode) and are deposited as Ni(s).

c) $E^\circ_{cell} = E^\circ_{red} + E^\circ_{ox} = -0.236\text{ V} + 0.744\text{ V} = 0.508\text{ V}$

d) $\Delta G^\circ = -nFE = -(6\text{ mol})(96500\text{ J}\cdot\text{mol}^{-1}\cdot\text{V}^{-1})(0.508\text{ V}) = -294000\text{ J} = -294\text{ kJ}$

$\Delta G^\circ = -RT\ln K$

e) $-294100\text{ J} = -(8.314\text{ J}\cdot\text{mol}^{-1}\cdot\text{K}^{-1})(298\text{ K})\ln K$ or $K = 10^{nE^\circ/0.592} = 10^{3.048/0.592} = 3.1\times10^{51}$

$\ln K = 118.7$ and $K = 3.62\times10^{51}$

f) $E = E^\circ - \frac{0.0257}{6}\ln\left(\frac{[.01]^2}{[.01]^3}\right) = 0.508\text{ V} - \frac{0.0257}{6}\ln(100)\text{ V} = 0.508 - 0.0197\text{ V} = 0.488\text{ V}$

5. (12%) Write net equations for each of the combinations of reactants below. Use appropriate ionic and molecular formulas and omit formulas for all ions or molecules that do not take part in a reaction. Write structural formulas for all organic substances. You need not balance the equations. All reactions occur in aqueous solution unless otherwise indicated.

- **a.** Solid ammonium chloride and solid calcium hydroxide are mixed.
- **b.** Excess carbon dioxide gas is bubbled into a sodium hydroxide solution.
- **c.** Sodium sulfite is added to a neutral potassium permanganate solution.
- **d.** Aqueous hydrofluoric acid is placed on a piece of silica.
- **e.** Chlorobenzene is heated with a mixture of concentrated nitric and sulfuric acids.
- **f.** Iodine-131 undergoes radioactive decay.

a) $NH_4Cl + Ca(OH)_2 \rightarrow CaCl_2 + NH_3 + H_2O$

b) $CO_2 + OH^- \rightarrow HCO_3^-$

c) $SO_3^{2-} + MnO_4^- \rightarrow SO_4^{2-} + MnO_2$

d) $HF + SiO_2 \rightarrow SiF_4 + H_2O$

e) $C_6H_5Cl + H^+ + NO_3^- \rightarrow$ 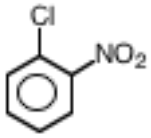

or 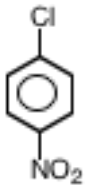

f) $^{131}_{53}I \rightarrow {}^{0}_{-1}\beta + {}^{131}_{54}Xe$ or $^{131}_{53}I \rightarrow {}^{4}_{2}He + {}^{127}_{51}Sb$ (for half credit)

6. (12%) The reaction of NO with O_2 to give NO_2 is an important step in the commercial production of HNO_3.

a. Describe an experiment to measure the rate of this reaction.

b. If the rate equation is found to be Rate = $k[NO]^2[O_2]$, give the effect on the rate of tripling the concentration of.

i. NO **ii.** O_2

c. These two mechanisms have been proposed for this reaction,

I $2NO + O_2 \rightarrow 2NO_2$

II $2NO \rightarrow N_2O_2$

$N_2O_2 + O_2 \rightarrow 2NO_2$

i. State and explain which of the two mechanisms is more likely.

ii. State and explain which of the two steps in mechanism II must be the slow step if this mechanism is to be consistent with the rate law in b.

a) The stoichiometry of the reaction is: $2NO(g) + O_2(g) \rightarrow 2NO_2(g)$ so there is a change in the number of moles of gas as the reaction goes forward. This reaction can be monitored by measuring the total pressure of the system as a function of time. Alternatively, the appearance of the red color of NO_2 can be measured (e.g. with a spectropohotometer.)

b) Because the rate law is Rate = $k[NO]^2[O_2]$, tripling the concentration of NO will cause the rate to increase by a factor of 9. Tripling the concentration of O_2 will cause the rate to increase by a factor of 3.

c) i. Mechanism is II more likely because mechanism one involves a trimolecular collision. Such a collision is uncommon. By contrast, II has a pair of bimolecular reactions which are considerably more likely to occur.

ii. Step 2 must be the slow step because it would have a rate law of Rate=$k[N_2O_2][O_2]$, but N_2O_2 is an intermediate whose concentration arises from the first step. With a slow second step, the first step achieves equilibrium, so $[N_2O_2] = K[NO]^2$ and the overall rate law would be, Rate = $k[NO]^2[O_2]$.

7. (16%) Account for the following observations,

a. The bond angle in H_2O (104.5°) is greater than that of H_2S (92°) but less than that in Cl_2O (110.8°).

b. The bond dissociation energy of Cl_2 (240 kJ·mol^{-1}) is greater than that of F_2 (154 kJ·mol^{-1}) or Br_2 (190 kJ·mol^{-1}).

c. The boiling point of NH_3 is higher (–33°C) than that of NF_3 (–129°C) but lower than that of NCl_3 (71°C).

d. SiF_4 is tetrahedral while SF_4 has a see-saw shape and XeF_4 is square planar.

a) The angle in H-O-H is greater than H-S-H because the bonding pairs in H-S-H are further from the S atom (the atomic orbitals used in S have electron density that is further from the nucleus) so they can be forced closer together by the lone pair electrons on the S. The Cl-O-Cl bond angle is larger than either of the because the Cl atoms are large which gives rise to steric interference that forces them apart.

b) The bond in Cl_2 is stronger than that in F_2 because the F atoms are sufficiently small that the lone pairs on the F atoms repel one another weakening the bond. The bond in Br_2 is weaker than that of Cl_2 because the obritals in the larger atom (Br) do not overlap as efficiently.

c) The boiling point of NH_3 is higher than that of NF_3 because NH_3 molecules can form hydrogen bonds with each other increasing the attractive forces relative to the dispersion and dipole forces between the NF_3 molecules. For NCl_3, the dispersion forces are sufficiently large (because of the large, polarizable Cl atoms) that they are stronger than the hydrogen bonding in NH_3.

d) SiF_4 is tetrahedral, with four bonding pairs about the central Si atom. SF_4 has 5 pairs of electrons (4 bonding and 1 lone pair) so it has a see-saw shape. XeF_4 has 6 pairs of electrons (4 bonding and 2 lone pairs) so it has a square planar shape.

8. (10%) There are six different isomers with the formula $C_4H_8O_2$ containing a $-CO_2$ group. When added to water two of the six are substantially more soluble than the other four.

a. Write structural formulas for the two water-soluble compounds and outline how their structures lead to their greater solubility.

b. State the name of the class of compounds represented by the other four isomers.

c. Draw structural formulas for any three of the four less soluble isomers.

d. Write an equation for the laboratory synthesis of one of these four isomers and name each of the reactants.

a)

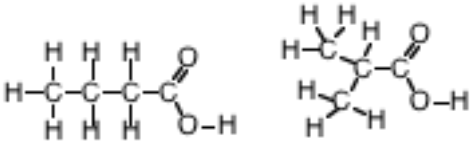

The two more soluble forms have –COOH groups that make them more soluble because that group allows for hydrogen bonding with water.

b) The less soluble isomers are esters.

c)

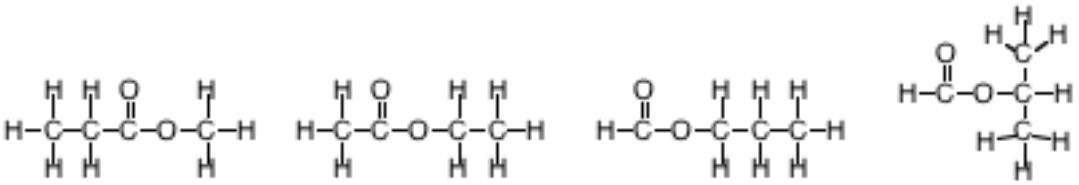

Any 3 of these four structures could be shown.

d)

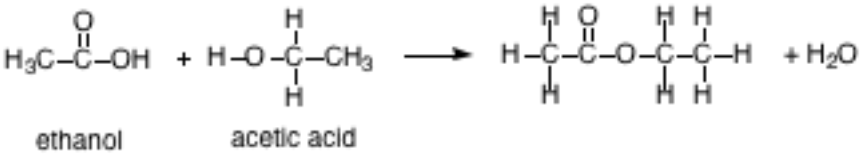

An example reaction would be:

END OF PART II

ABBREVIATIONS AND SYMBOLS					
amount of substance	n	equilibrium constant	K	measure of pressure	mmHg
ampere	A	Faraday constant	F	milli- prefix	m
atmosphere	atm	formula molar mass	M	molal	m
atomic mass unit	u	free energy	G	molar	M
atomic molar mass	A	frequency	ν	mole	mol
Avogadro constant	N_A	gas constant	R	Planck's constant	h
Celsius temperature	°C	gram	g	pressure	P
centi- prefix	c	heat capacity	C_p	rate constant	k
coulomb	C	hour	h	retention factor	R_f
electromotive force	E	joule	J	second	s
energy of activation	E_a	kelvin	K	speed of light	c
enthalpy	H	kilo- prefix	k	temperature, K	T
entropy	S	liter	L	time	t
				volt	V

CONSTANTS

$R = 8.314\ \text{J·mol}^{-1}\text{·K}^{-1}$

$R = 0.0821\ \text{L·atm·mol}^{-1}\text{·K}^{-1}$

$1\ F = 96{,}500\ \text{C·mol}^{-1}$

$1\ F = 96{,}500\ \text{J·V}^{-1}\text{·mol}^{-1}$

$N_A = 6.022 \times 10^{23}\ \text{mol}^{-1}$

$h = 6.626 \times 10^{-34}\ \text{J·s}$

$c = 2.998 \times 10^{8}\ \text{m·s}^{-1}$

USEFUL EQUATIONS

$$E = E^o - \frac{RT}{nF}\ln Q \qquad \ln K = \left(\frac{-\Delta H}{R}\right)\left(\frac{1}{T}\right) + c \qquad \ln\left(\frac{k_2}{k_1}\right) = \frac{E_a}{R}\left(\frac{1}{T_1} - \frac{1}{T_2}\right)$$

PERIODIC TABLE OF THE ELEMENTS

1 **H** 1.008																	2 **He** 4.003
3 **Li** 6.941	4 **Be** 9.012											5 **B** 10.81	6 **C** 12.01	7 **N** 14.01	8 **O** 16.00	9 **F** 19.00	10 **Ne** 20.18
11 **Na** 22.99	12 **Mg** 24.31											13 **Al** 26.98	14 **Si** 28.09	15 **P** 30.97	16 **S** 32.07	17 **Cl** 35.45	18 **Ar** 39.95
19 **K** 39.10	20 **Ca** 40.08	21 **Sc** 44.96	22 **Ti** 47.88	23 **V** 50.94	24 **Cr** 52.00	25 **Mn** 54.94	26 **Fe** 55.85	27 **Co** 58.93	28 **Ni** 58.69	29 **Cu** 63.55	30 **Zn** 65.39	31 **Ga** 69.72	32 **Ge** 72.61	33 **As** 74.92	34 **Se** 78.96	35 **Br** 79.90	36 **Kr** 83.80
37 **Rb** 85.47	38 **Sr** 87.62	39 **Y** 88.91	40 **Zr** 91.22	41 **Nb** 92.91	42 **Mo** 95.94	43 **Tc** (98)	44 **Ru** 101.1	45 **Rh** 102.9	46 **Pd** 106.4	47 **Ag** 107.9	48 **Cd** 112.4	49 **In** 114.8	50 **Sn** 118.7	51 **Sb** 121.8	52 **Te** 127.6	53 **I** 126.9	54 **Xe** 131.3
55 **Cs** 132.9	56 **Ba** 137.3	57 **La** 138.9	72 **Hf** 178.5	73 **Ta** 181.0	74 **W** 183.8	75 **Re** 186.2	76 **Os** 190.2	77 **Ir** 192.2	78 **Pt** 195.1	79 **Au** 197.0	80 **Hg** 200.6	81 **Tl** 204.4	82 **Pb** 207.2	83 **Bi** 209.0	84 **Po** (209)	85 **At** (210)	86 **Rn** (222)
87 **Fr** (223)	88 **Ra** (226)	89 **Ac** (227)	104 **Rf** (261)	105 **Db** (262)	106 **Sg** (263)	107 **Bh** (262)	108 **Hs** (265)	109 **Mt** (266)	110 **Ds** (269)	111 **Rg** (272)	112 **Uub** (277)		114 **Uuq** (2??)		116 **Uuh** (2??)		118 **Uuo** (2??)

58 **Ce** 140.1	59 **Pr** 140.9	60 **Nd** 144.2	61 **Pm** (145)	62 **Sm** 150.4	63 **Eu** 152.0	64 **Gd** 157.3	65 **Tb** 158.9	66 **Dy** 162.5	67 **Ho** 164.9	68 **Er** 167.3	69 **Tm** 168.9	70 **Yb** 173.0	71 **Lu** 175.0
90 **Th** 232.0	91 **Pa** 231.0	92 **U** 238.0	93 **Np** 237.0	94 **Pu** (244)	95 **Am** (243)	96 **Cm** (247)	97 **Bk** (247)	98 **Cf** (251)	99 **Es** (252)	100 **Fm** (257)	101 **Md** (258)	102 **No** (259)	103 **Lr** (260)